Date : _____ Name : _____

Score : _____

# Choose the Correct Shape

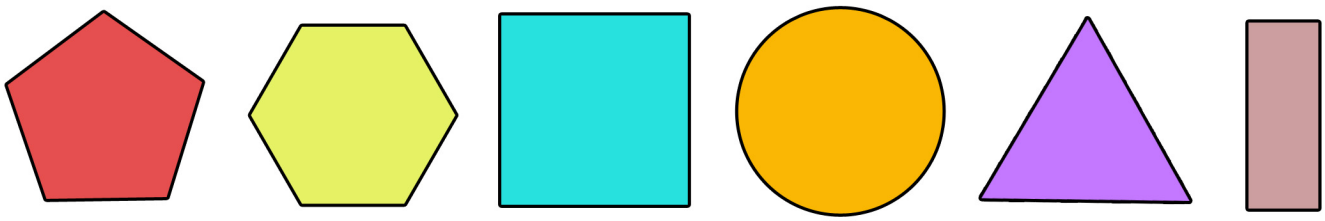

**Which of these is a Pentagon ?**

☐ ☐ ☐ ☐ ☐ ☐

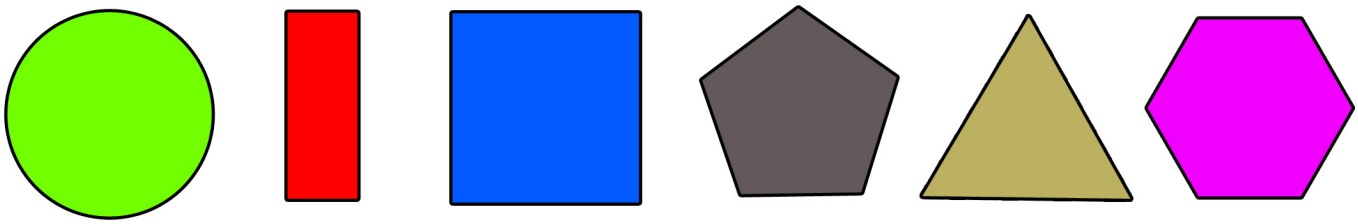

**Which of these is a Circle ?**

☐ ☐ ☐ ☐ ☐ ☐

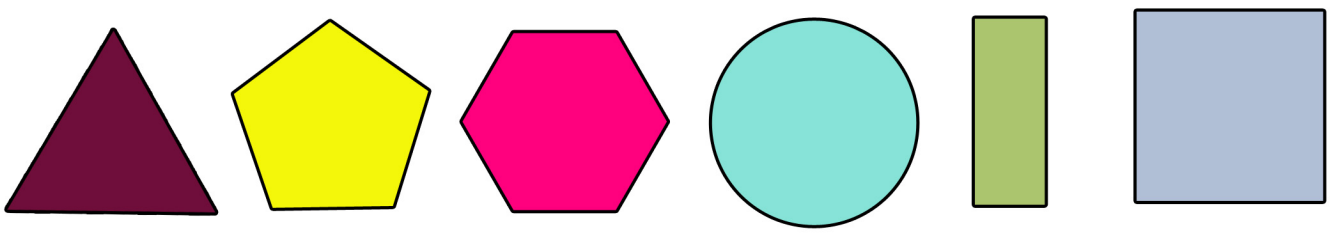

**Which of these is a Triangle ?**

☐ ☐ ☐ ☐ ☐ ☐