Date : _____ Name : _____

Score : _____

Choose the Correct Shape

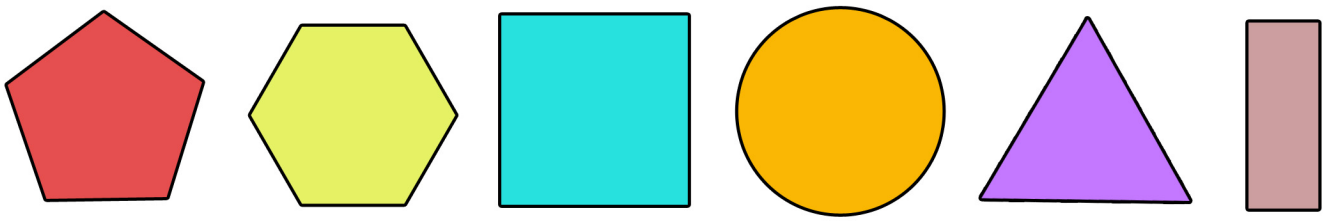

Which of these is a Pentagon ?

☑ ☐ ☐ ☐ ☐ ☐

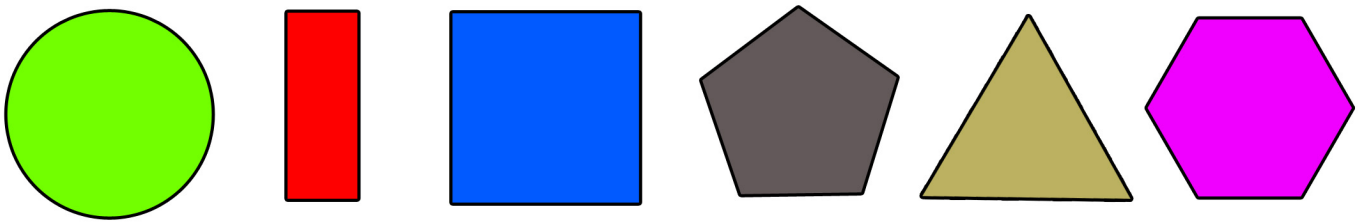

Which of these is a Circle ?

☑ ☐ ☐ ☐ ☐ ☐

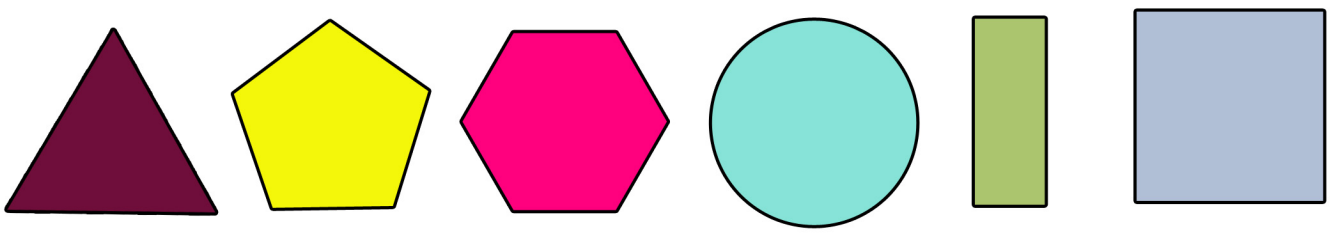

Which of these is a Triangle ?

☑ ☐ ☐ ☐ ☐ ☐